SCHEDE PER SVILUPPARE L’INTELLIGENZA NUMERICA

• Conta, sottrai e scrivi il risultato nel riquadro di destra.

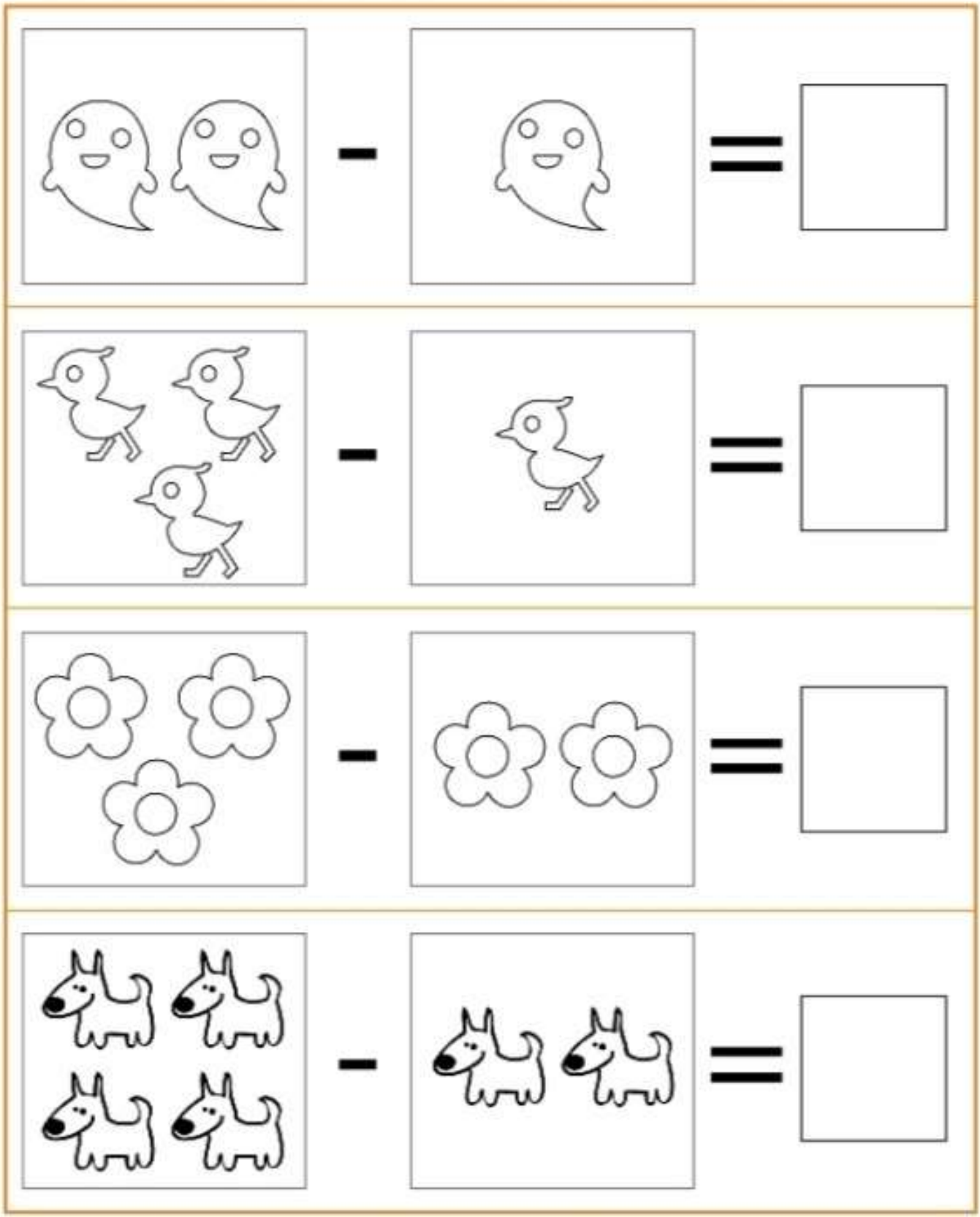

• Conta, somma e scrivi il risultato nel riquadro di destra.

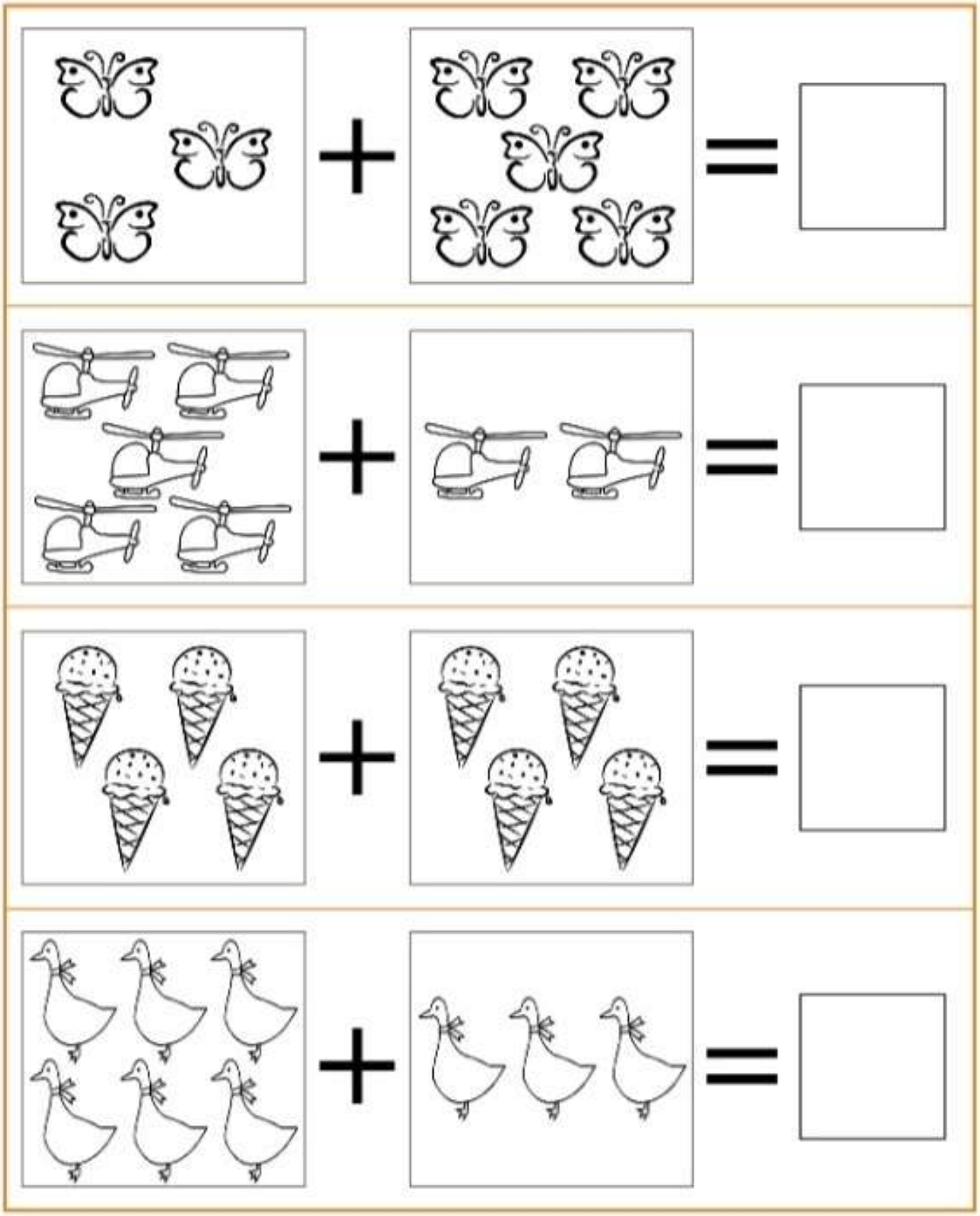

- Conta i punti neri e collega con una freccia il numero corrispondente.

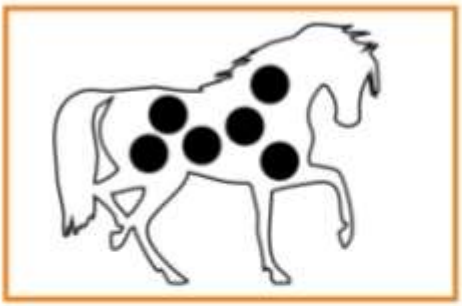

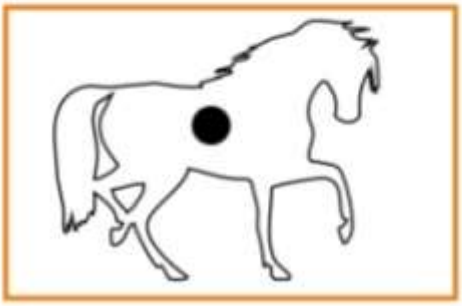

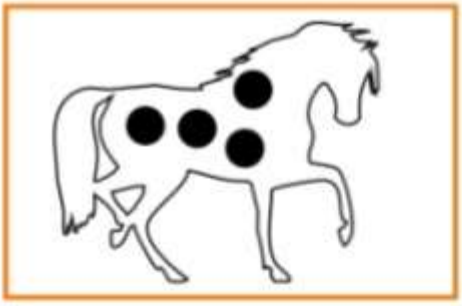

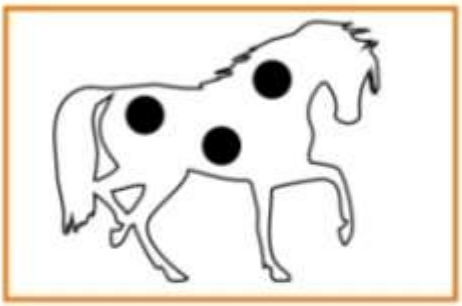

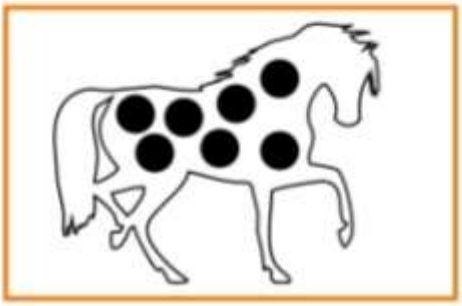

1

7

6

4

3

RICONOSCI LE QUANTITA'

SCRIVI I NUMERI NEI QUADRATINI VUOTI

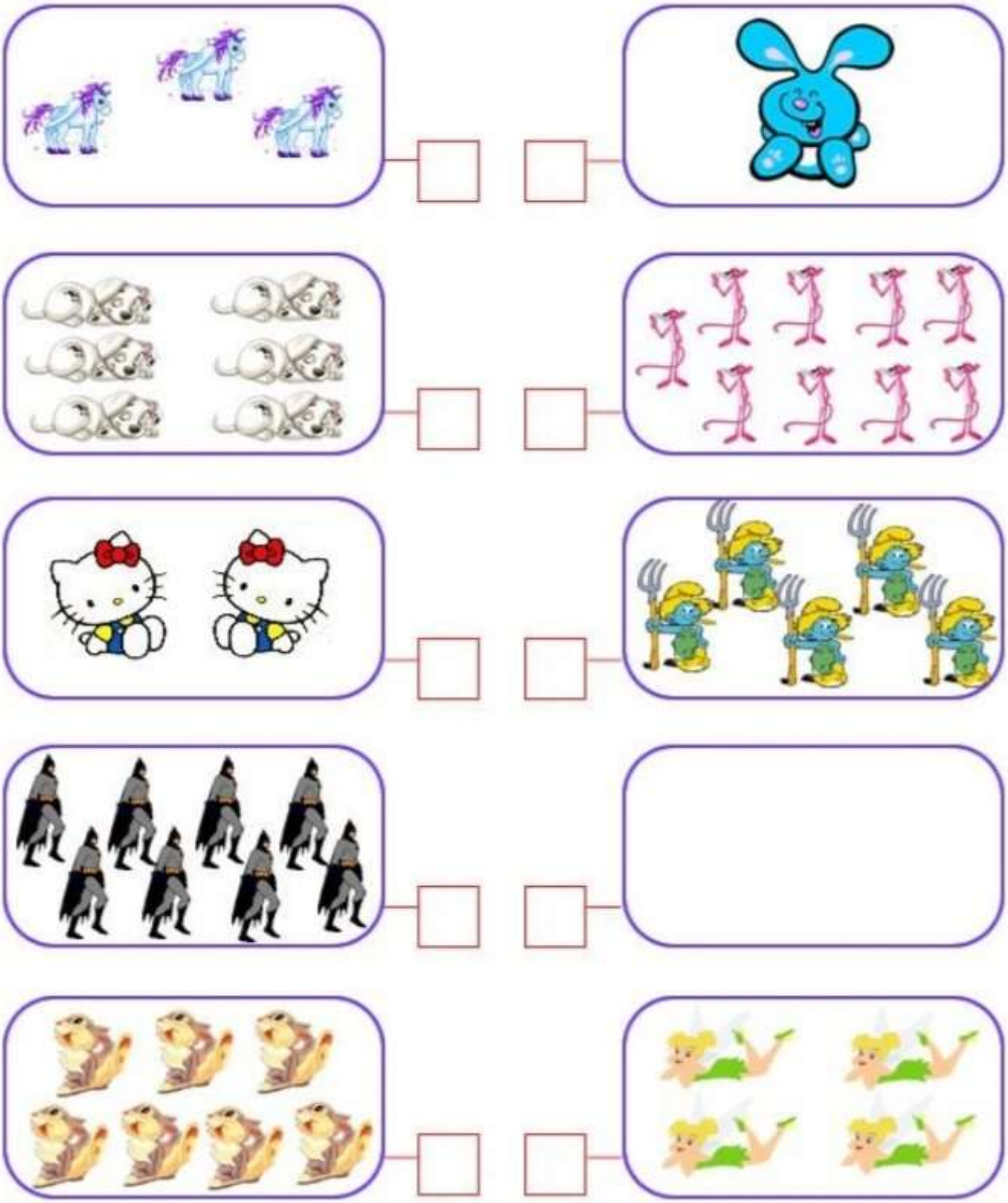

COLLEGA OGNI GRUPPO AL NUMERO ESATTO.

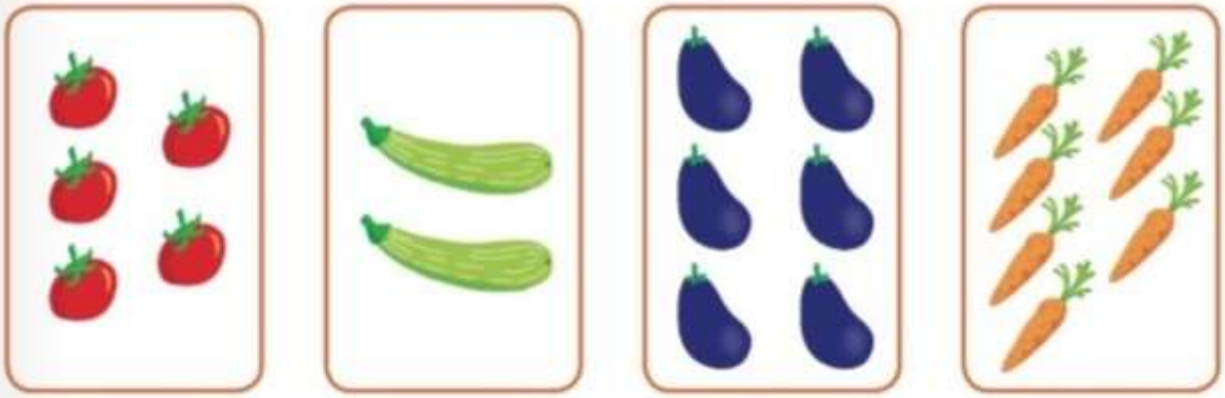

2 7 5 6

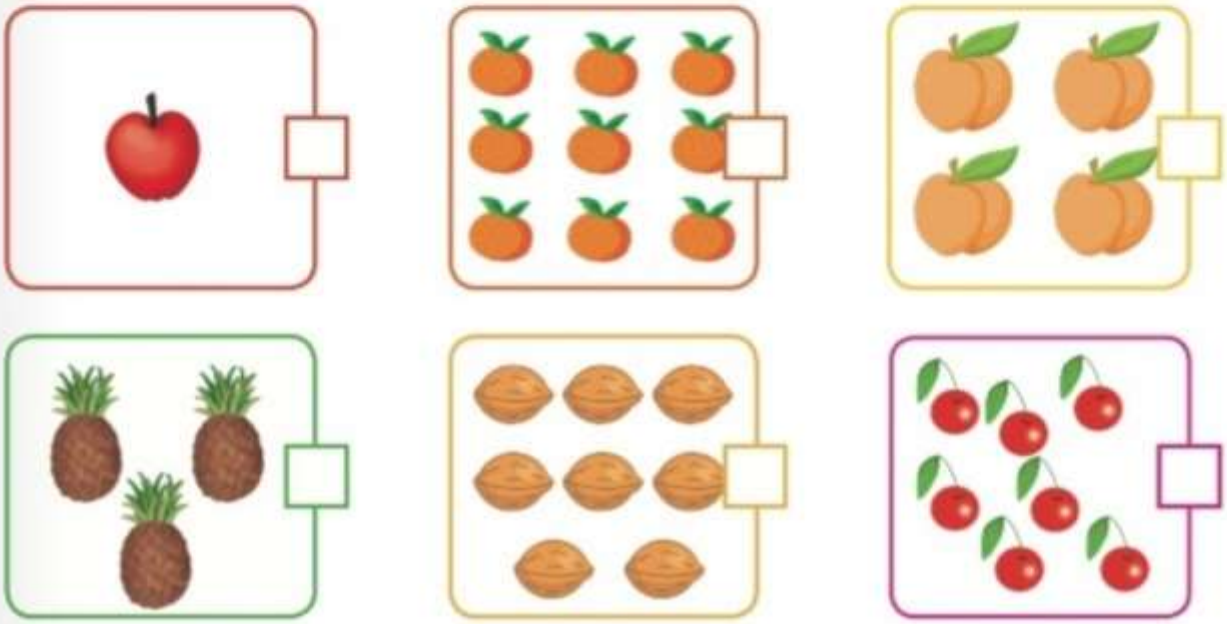

CONTA E SCRIVI IL NUMERO ESATTO.

Una storia ... matematica

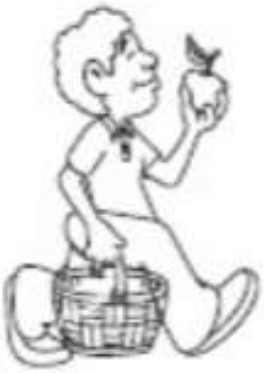	Un bambino di nome Mario è molto goloso di mele. Un giorno si accorge di averle finite, così, mangiando l'ultima, prende il cestino e va nel frutteto del nonno per raccoglierne altre.
Dal primo albero raccoglie alcune mele.	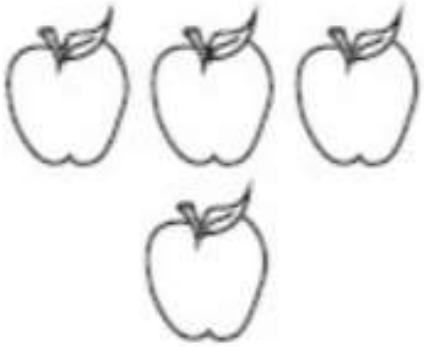
Poi pensa che sono poche, così dal secondo albero ne raccoglie delle altre.	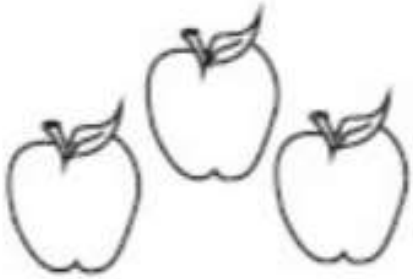
Ora il cestino è pieno. Quante mele ha raccolto Che operazione matematica hai fatto? Scrivila.	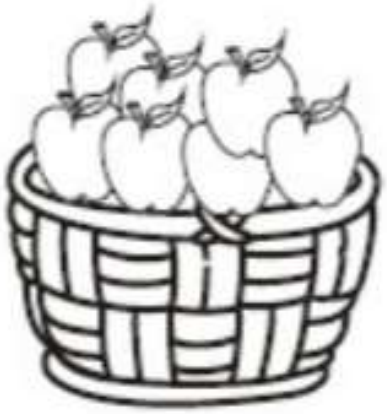

Unisci i puntini in ordine alfabetico

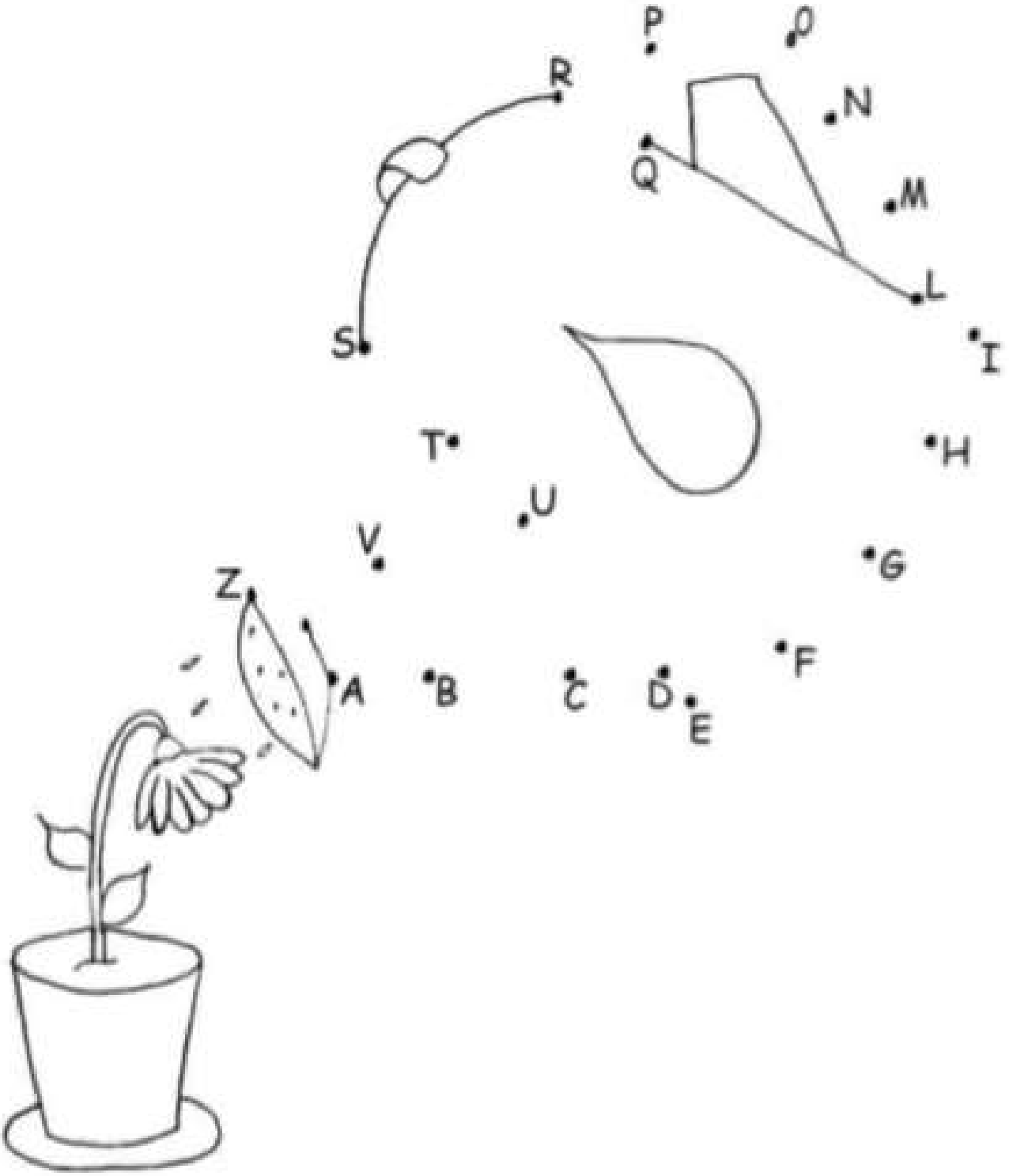

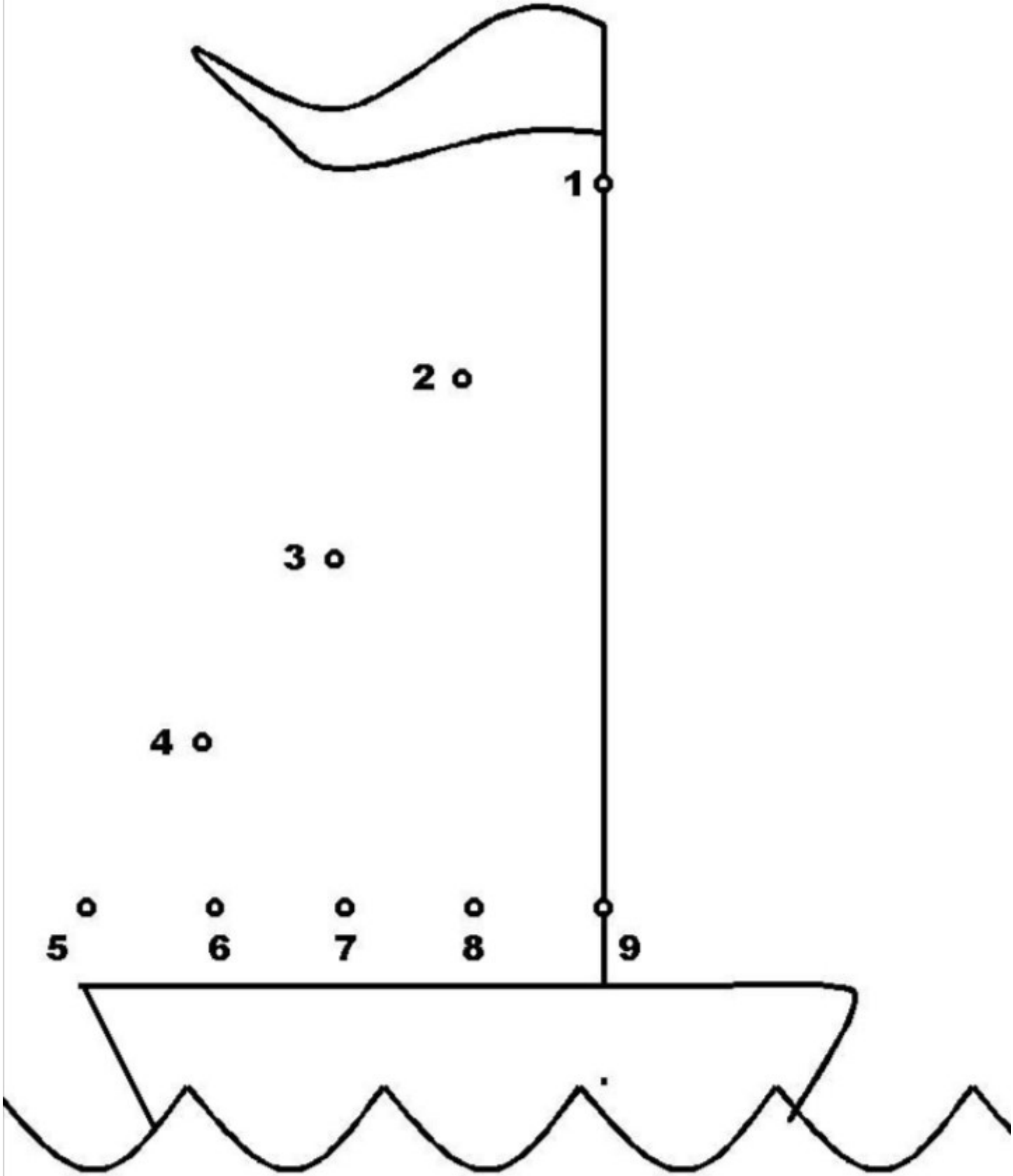
1
2
3
4
5
6
7
8
9