ROMPICAPO

A QUALE DI QUESTI CUBI CORRISPONDE QUELLO APERTO QUI SOPRA?

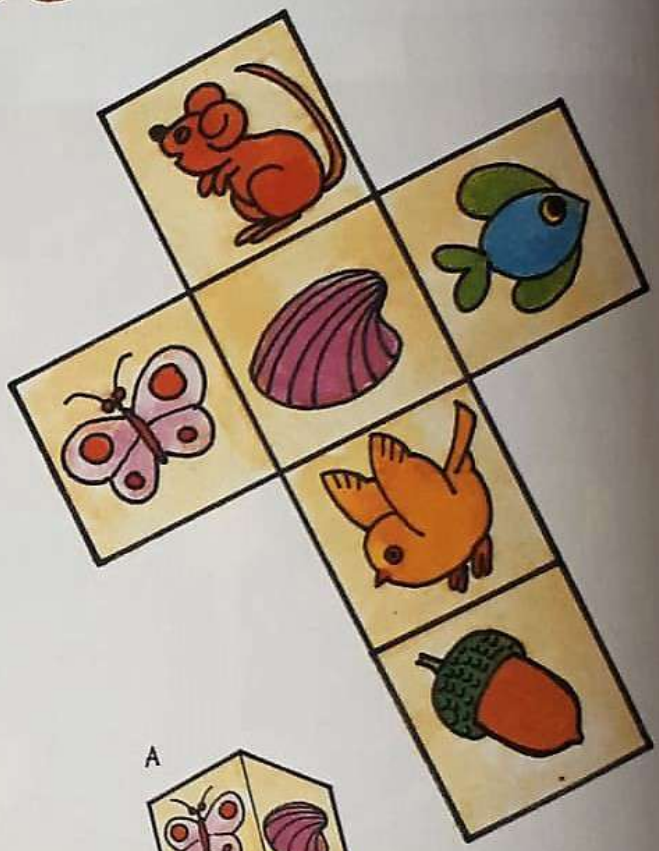

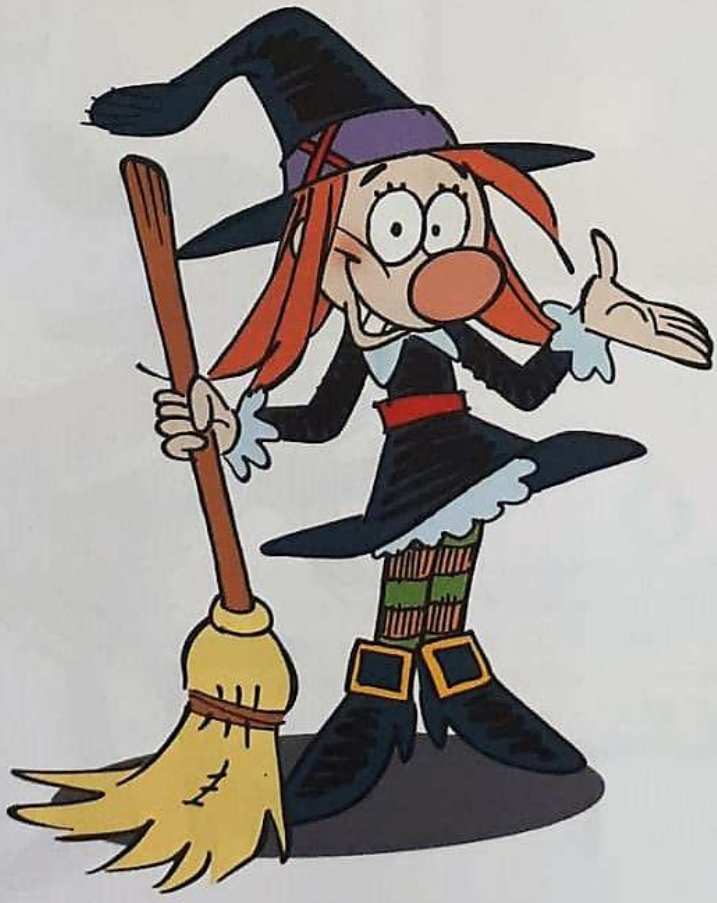

A

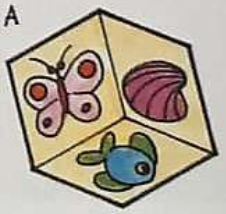

B

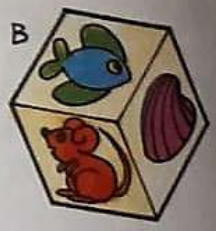

C

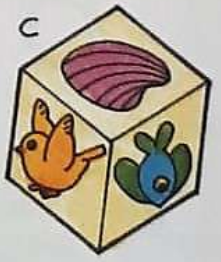

D

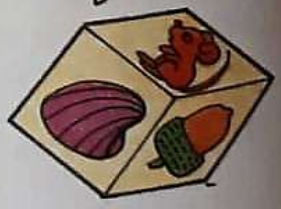

AGGIUNGI O TOGLI?

Completa lo schema scrivendo negli spazi vuoti i segni + e − in modo che le operazioni, nelle colonne e nelle righe, corrispondano al risultato.

5		5		3	=	7
2		3		3	=	2
1		6		2	=	5
=		=		=		=
4		2		4	=	10

LE MUCCHE

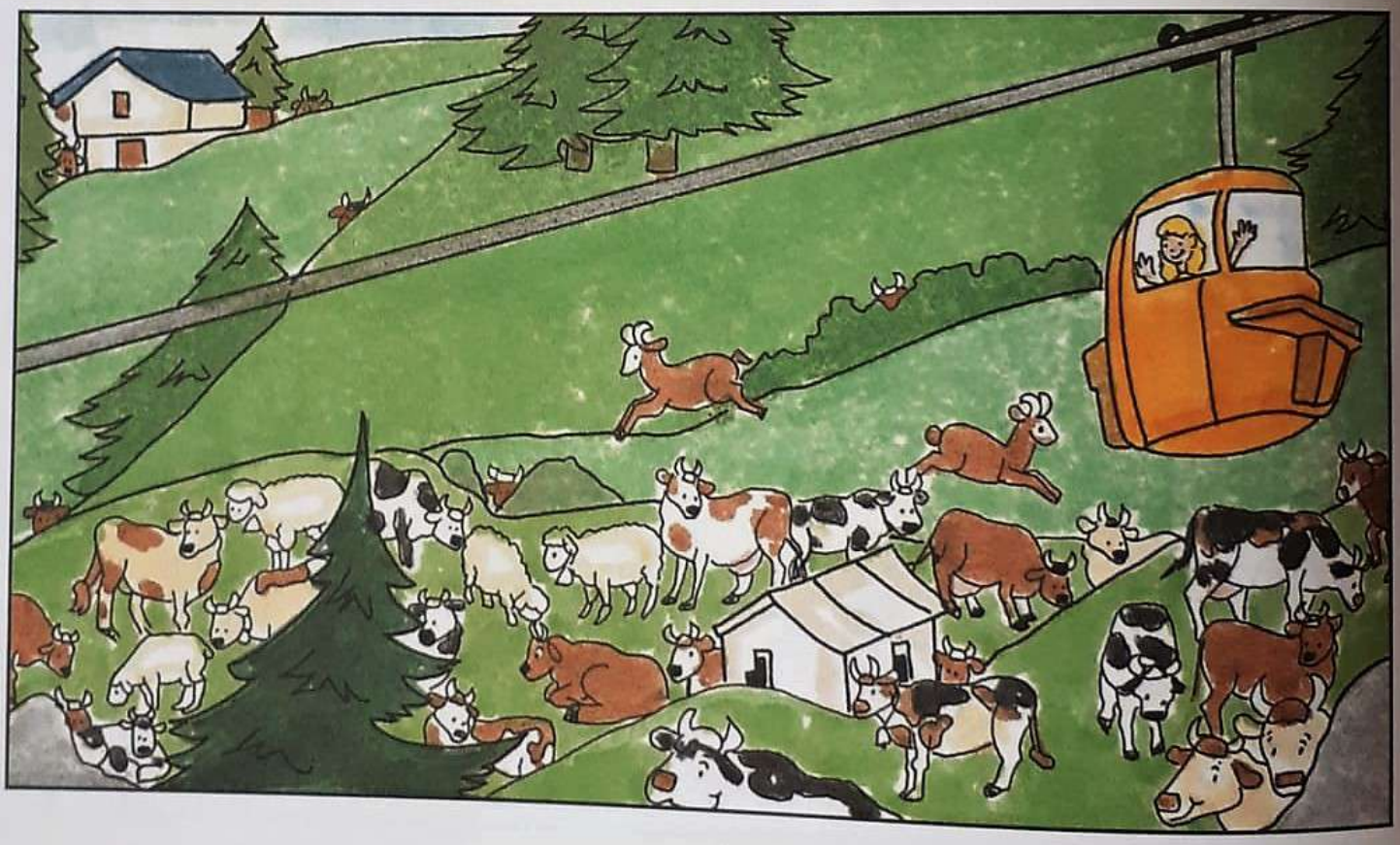

Quante mucche Pino e il professore riescono a contare dall'alto della loro mongolfiera?

REBUS

FRASE: 8, 3, 5.

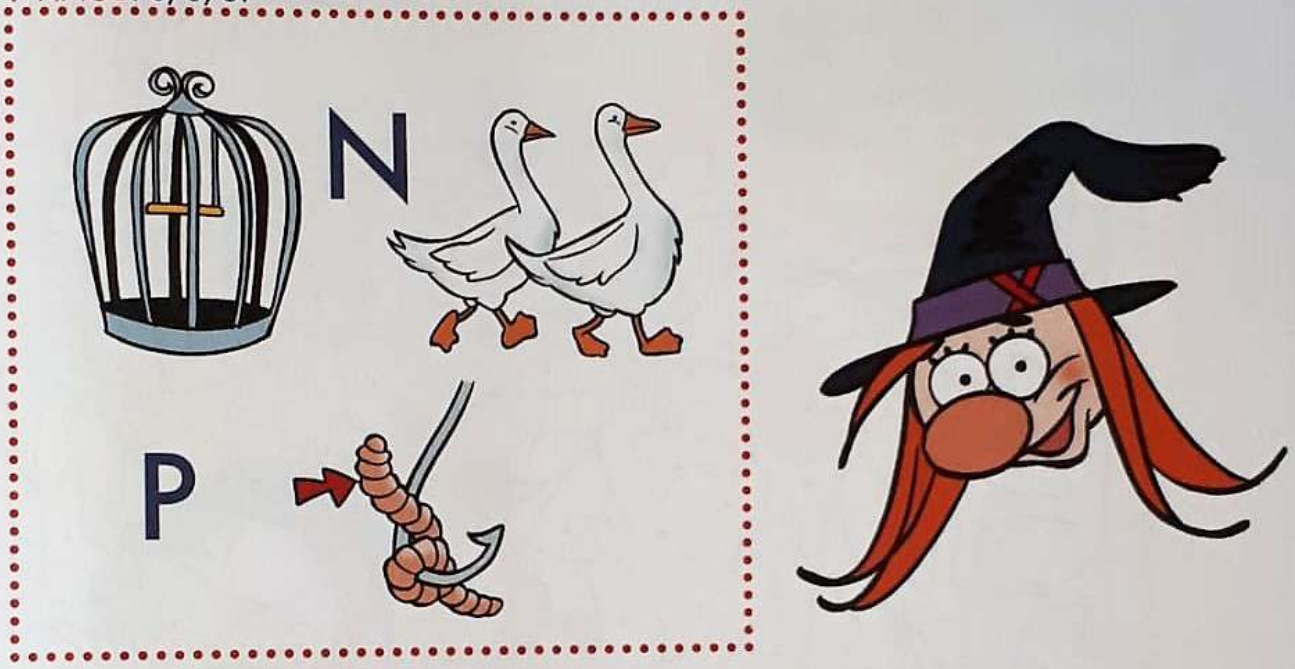

FRASE: 5, 2, 10.

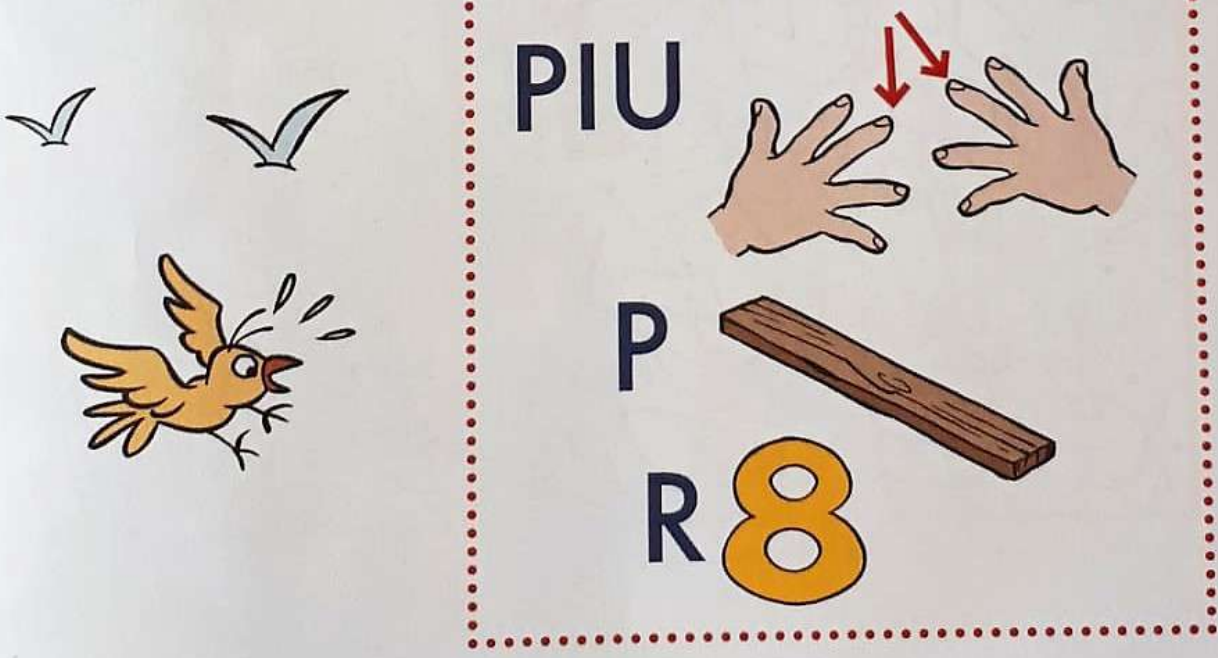

ROMPICAPO

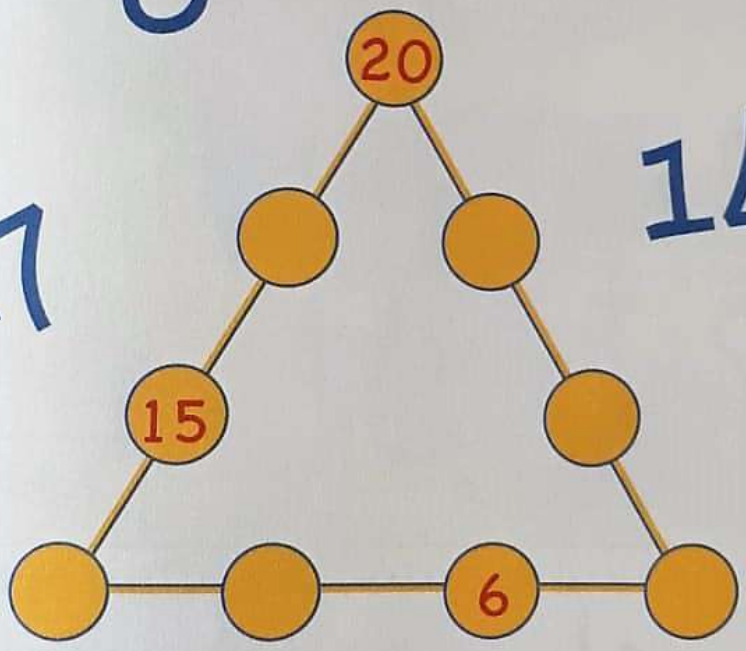

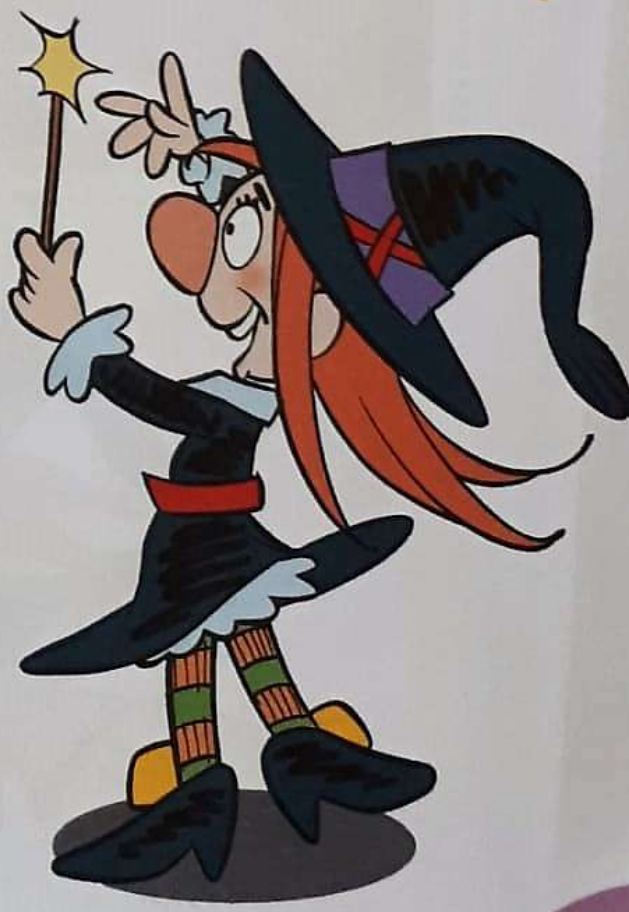

INSERISCI NEI CERCHIETTI I 6 NUMERI, IN MODO CHE SU OGNI LATO LA LORO SOMMA SIA SEMPRE 60!

8 16 14 17 10 23